Downloaded from www.studiestoday.com

Name _____ Roll No. _____

(Class-VI) [Math SA-II]

Worksheet - 14

Class VI

Chapter - 13 (Symmetry)

1. Draw line of symmetry for following figures ?

a) 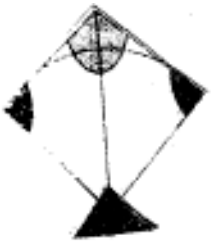

b) 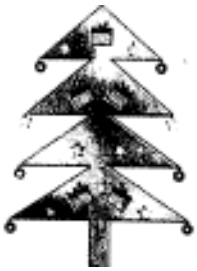

c) 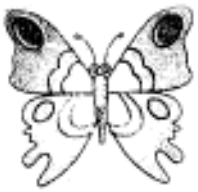

2. Draw mirror image of following words

C ____ J ____

U ____ T ____

3. Match the following :-

	Figures	Line of Symmetry
a)	Equilateral triangle	four
b)	Square	Many
c)	Circle	Three

4.

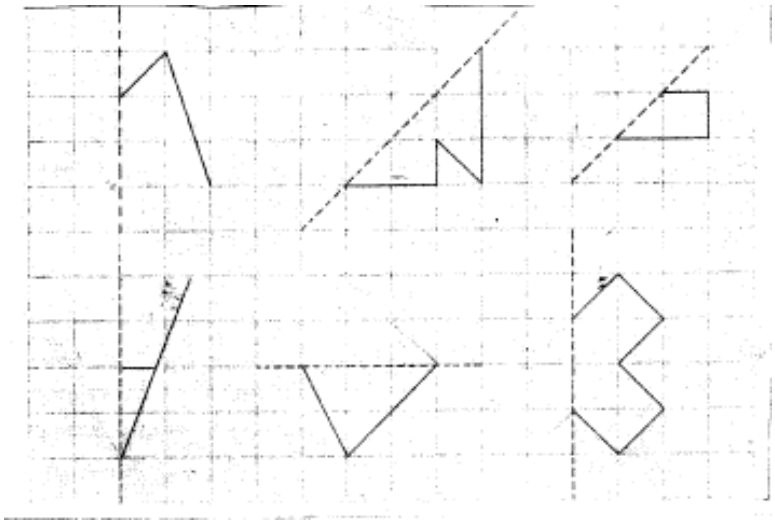

Draw other half of each figure to make it symmetrical. In each figure the dotted line is the line of symmetry.

Downloaded from www.studiestoday.com