Downloaded from www.studiestoday.com

Topic: Tenths and Hundredths

Date :_____

Worksheet No : 3 Month: _____

Competency : Ability to compute

I Write these as decimals

a) 15m 35cm = _____ b) 50m 30cm = _____

c) 80 paise = _____ d) 45 ml = _____

e) 5l 750ml = _____ f) 12kg 500g = _____

II Solve the following

a) 5.245 + 10 + 315

b) 32.34 + 0.17 + 7.39

c) 348.60 – 78.05

d) 29.3 x 4.2

Teacher's Sign _____ Parents Sign_____

Downloaded from www.studiestoday.com