Downloaded from www.studiestoday.com

Topic: Smart Charts

Date : _____

Worksheet No : 1 Month: _____

Competency : Formation of Numbers

Ajay made a record of his favourite animals he saw in the zoo. Make a tally chart and answer the following questions

Animals	Tally marks	Numbers

a. How many animals did Ajay see altogether?

b. Which animal is least in number?

c. Which animal is maximum in number?

Teacher's Sign _____ Parents Sign_____

Downloaded from www.studiestoday.com