Downloaded from www.studiestoday.com

Topic :- How many Squares?

Worksheet 1

Date: _____
Month:_____

Competency Understanding Basic Concepts

Find the perimeter of the following:-

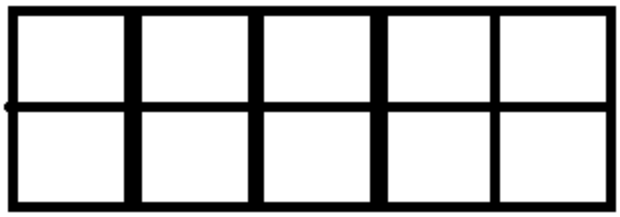

_____

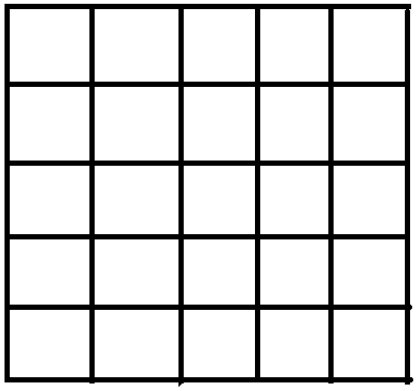

_____

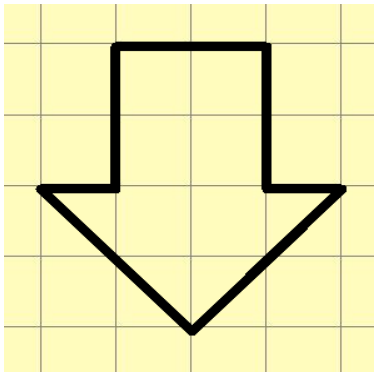

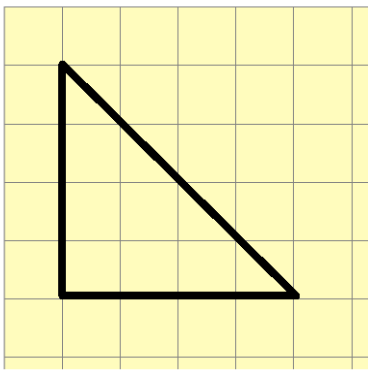

Find the area of the following figures:-

Teacher's Signature

Parent's Signature

Downloaded from www.studiestoday.com