Downloaded from www.studiestoday.com

SUBJECT: MATHEMATICS

CLASS: V

Q1.

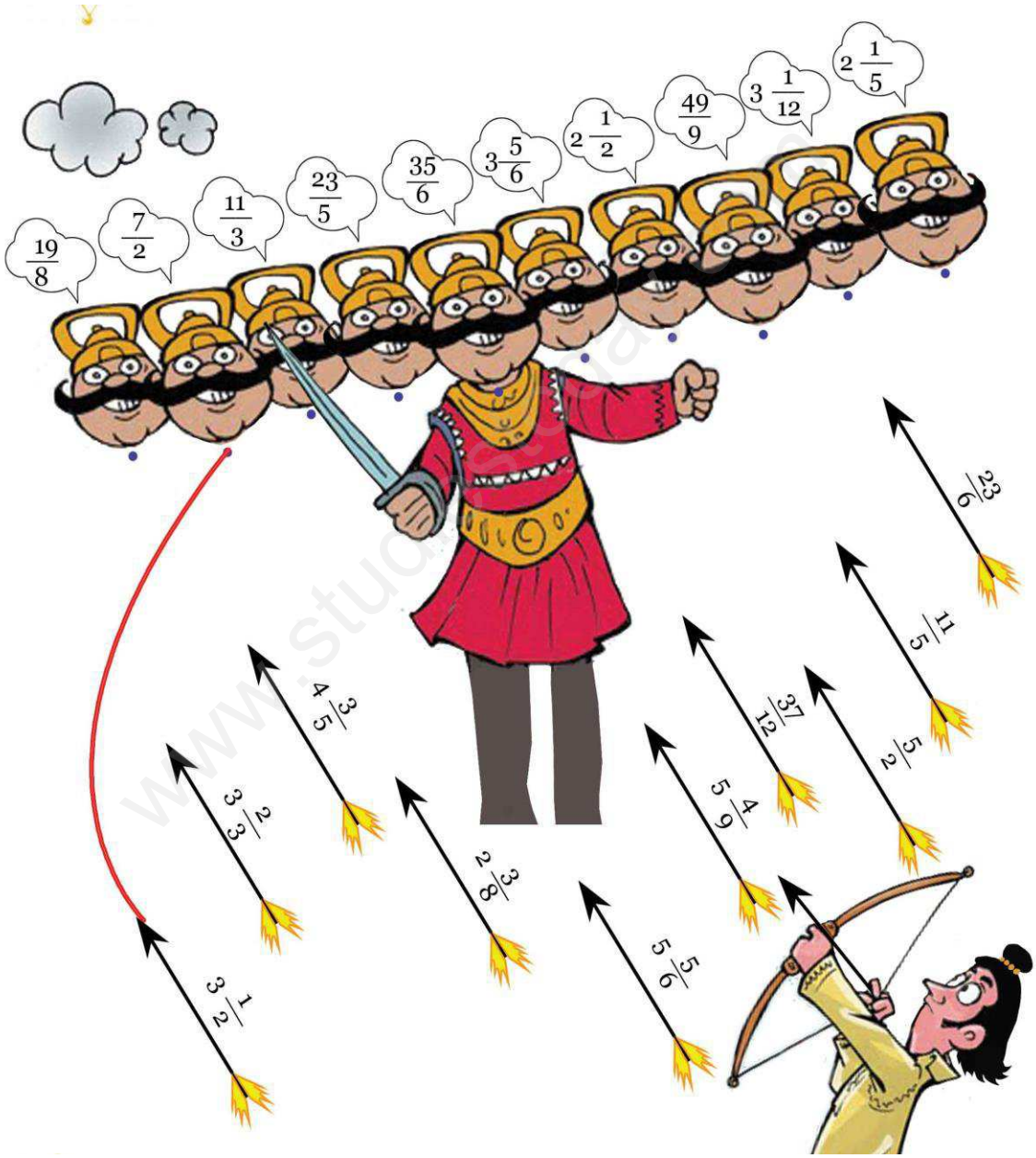

Using fraction conversion, match the arrows with the correct head of Ravan to destroy him.

Downloaded from www.studiestoday.com

Downloaded from www.studiestoday.com

Q2. Compare the following.

1.	Which fraction is greater ? ☐ $\frac{4}{9}$ 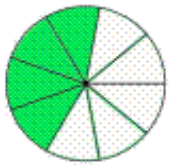 ☐ $\frac{5}{7}$ 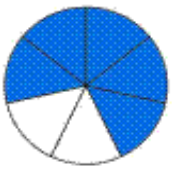
2.	Which fraction is less ? ☐ $\frac{2}{5}$ 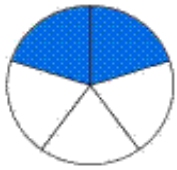 ☐ $\frac{3}{8}$ 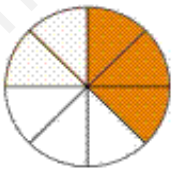
3.	Which fraction is greater ? ☐ $\frac{2}{4}$ 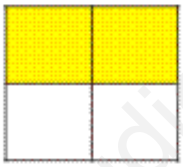 ☐ $\frac{6}{8}$ 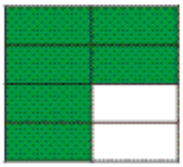
4.	Which fraction is less ? ☐ $\frac{3}{6}$ 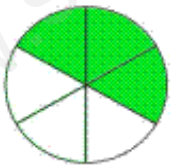 ☐ $\frac{7}{9}$ 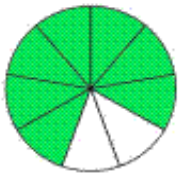
5.	Which fraction is less ? ☐ $\frac{7}{10}$ 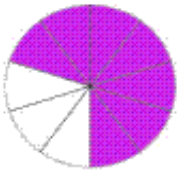 ☐ $\frac{3}{7}$ 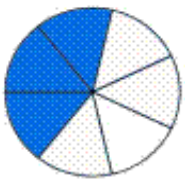

www.studiestoday.com

Downloaded from www.studiestoday.com