Downloaded from www.studiestoday.com

Topic : Does it look the same

Worksheet 2

Date: _____

Month:_____

COMPETENCY: Problem Solving Ability

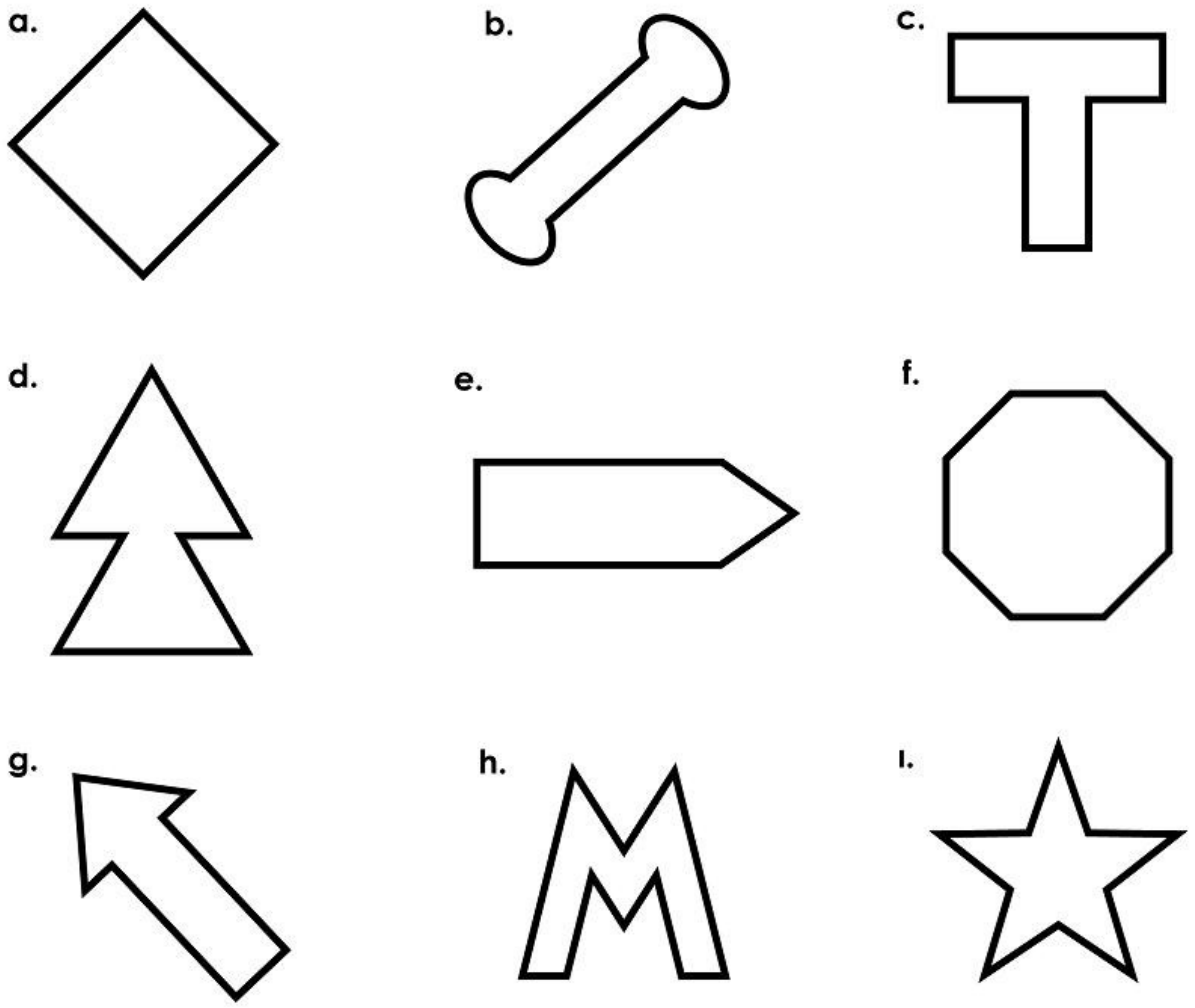

Draw lines of symmetry on the shapes below. Some shapes may have more than one line of symmetry

Teacher's Sign _____ Parent's Sign_____

Downloaded from www.studiestoday.com