Downloaded from www.studiestoday.com

Topic : Does it look the same

Worksheet 1

Date: _____
Month:_____

COMPETENCY: understanding basic concepts

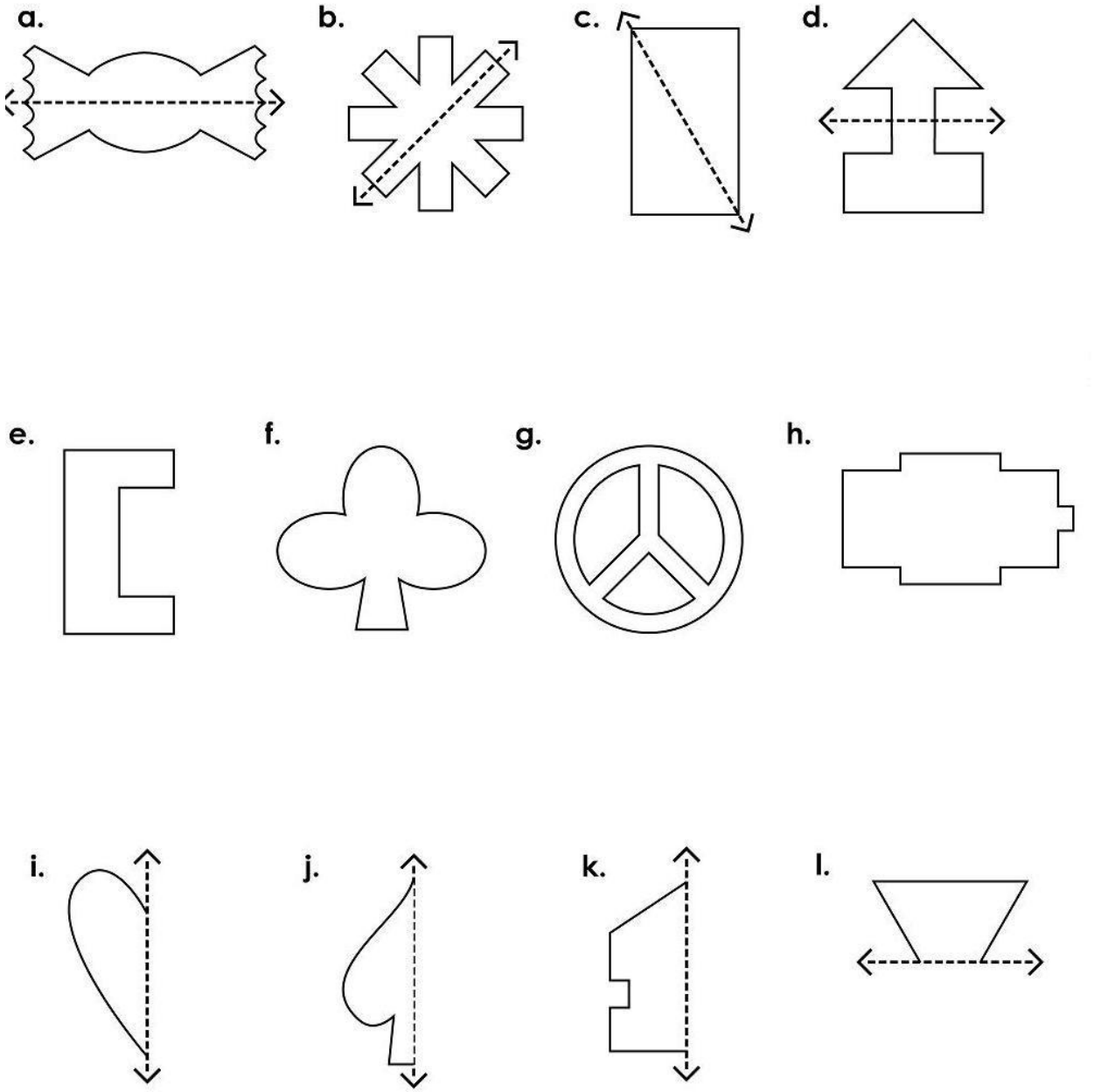

Observe and write whether the dotted line on each shape represents a line of symmetry.
(Write yes or no.)

Teacher's Sign _____ Parent's Sign_____

Downloaded from www.studiestoday.com