Downloaded from www.studiestoday.com

Topic: Area and Its Boundary

Date : _____

Worksheet No : 1 Month: _____

Competency : Understanding basic concepts

Observe the following, name them and complete the table

Object	Name	No. of faces	No. of edges	No. of corners
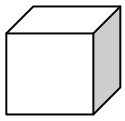				
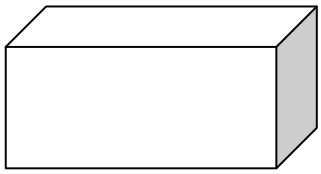				
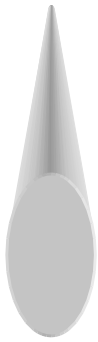				
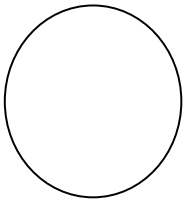				
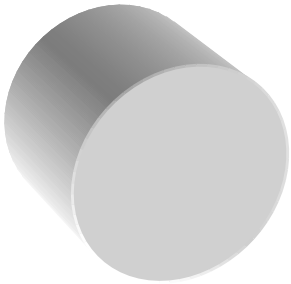				

Teacher's Sign _____ Parents Sign_____

Downloaded from www.studiestoday.com