Downloaded from www.studiestoday.com

CHENNAI PUBLIC SCHOOL

◈ Anna Nagar ◈ Chennai -600 101

WEEKEND WORKSHEET – IV

MATHEMATICS

Class ▸	IV	Section ▸		Date ▸	18.07.2014
Name ▸				Roll No. ▸	

Tell whether the dotted line on each shape represents a line of symmetry. Write yes or no.

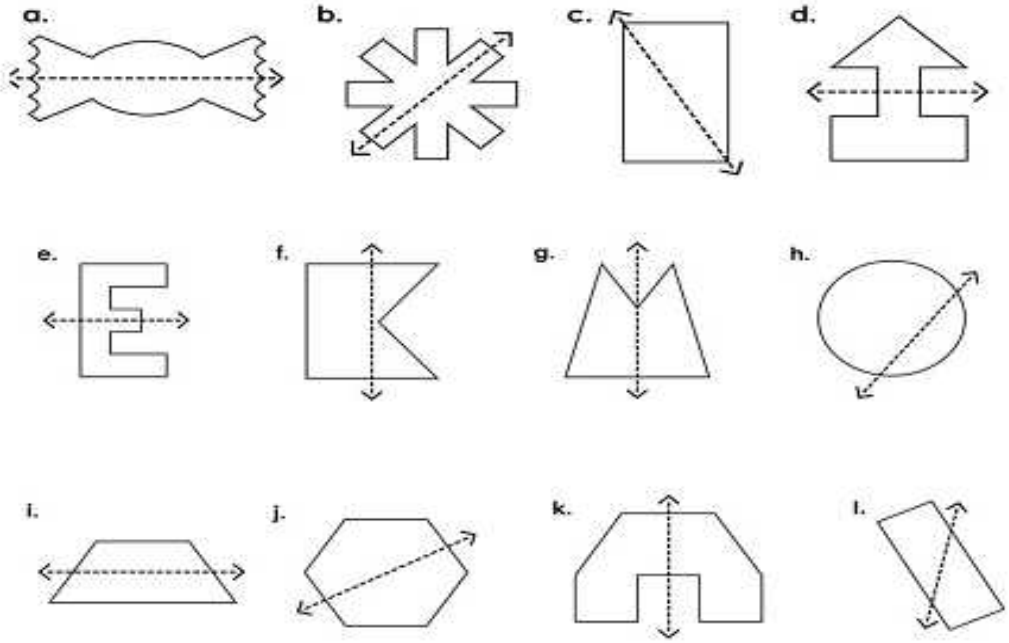

Draw the second half of each symmetrical letter.

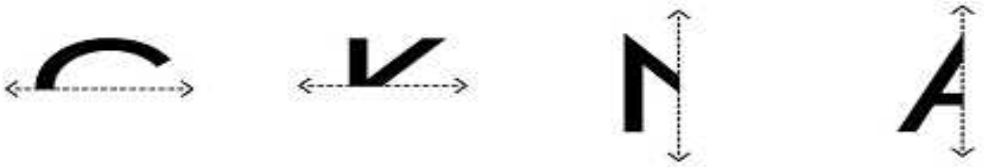

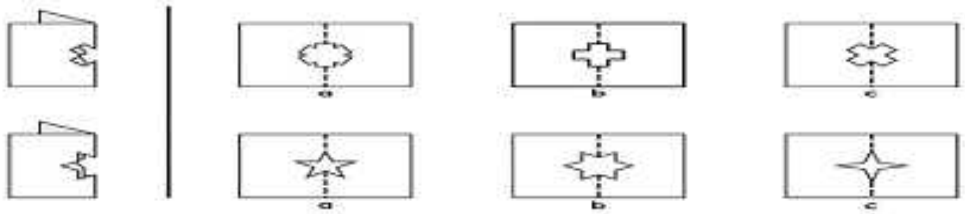

The pictures on the left have been folded on a line of symmetry. Circle the shape you would see when each paper is unfolded.

Downloaded from www.studiestoday.com