Downloaded from www.studiestoday.com

Topic: How Heavy? How Light?

Date_____

WORK SHEET No. 1

Month_____

Competency :-Understanding Basic Concepts

I. Tick the one which has more weight.

a) Elephant / Dog

c) Table / School Bag

b) Book / Pencil

d) Scale / Chair

II. Which pan will go down show by drawing an arrow.

Loaf of bread

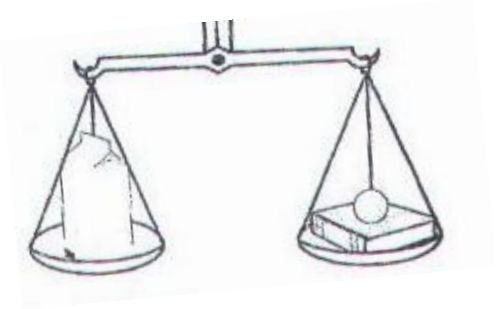

book

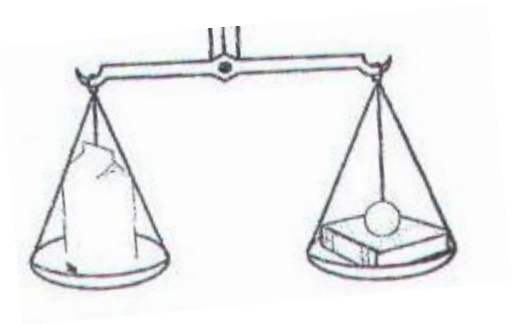

250gm
310gm

125gm
360gm

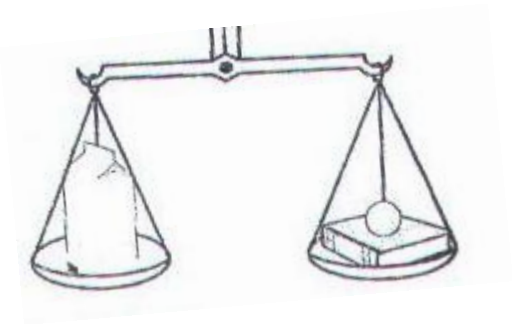

245gm
430 gm

270gm
315gm

Teacher's sign.

Parents' sign.

Downloaded from www.studiestoday.com