Downloaded from www.studiestoday.com

WORK SHEET NO. 3 Date_____

Month_____

Competency: Ability to Compute

1.

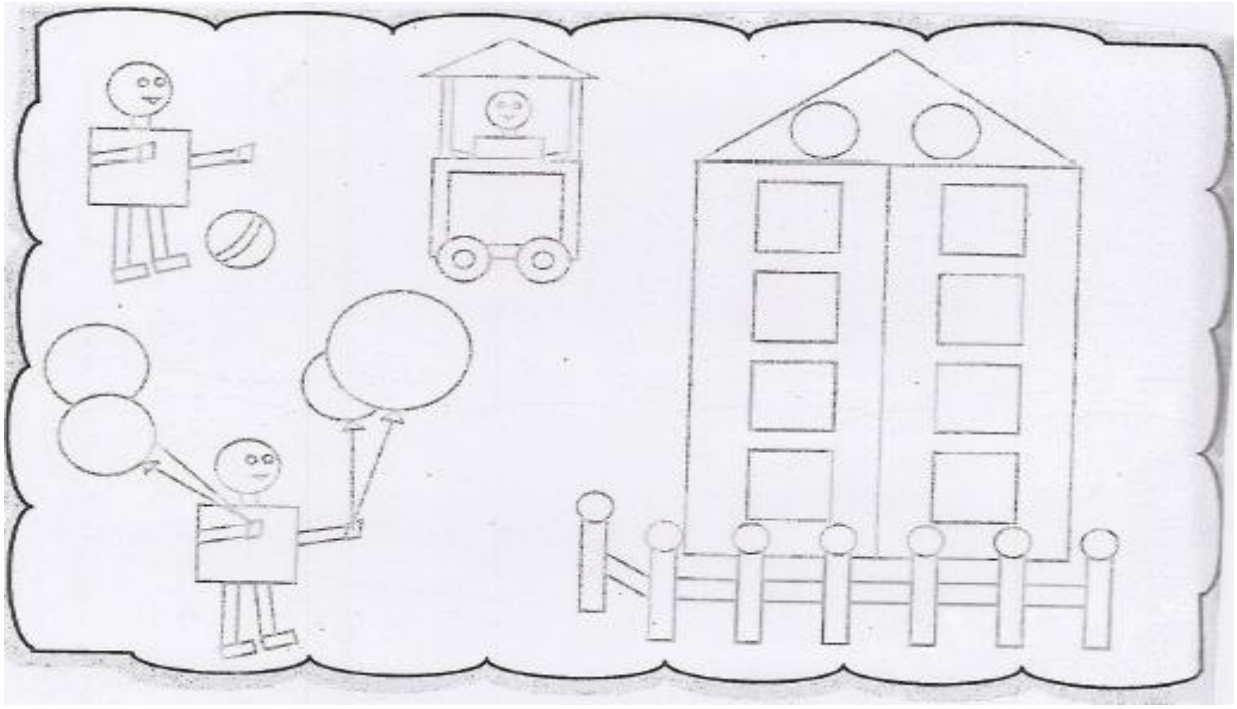

Count the number of squares, rectangles, triangles and circles in the following picture.

Number of □ = _____

Number of ○ = _____

Number of △ = _____

Number of ▭ = _____

Teacher's Signature **Parent's signature**

Downloaded from www.studiestoday.com