Downloaded from www.studiestoday.com

THE AIR FORCE SCHOOL
Class III MATHS HW WORKSHEET
SUBMISSION DATE: 5 Sep, 2014

Read and complete the following.

1. 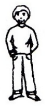 boy has 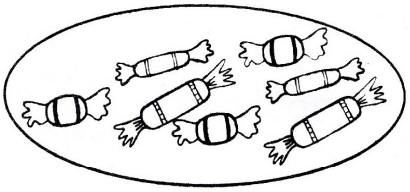

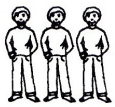 boys will have _____ toffees.

2. One box has 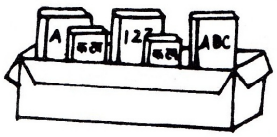 books.

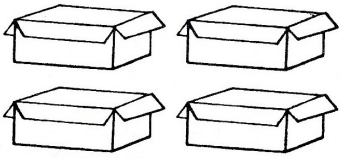 will have _____ books.

3. One 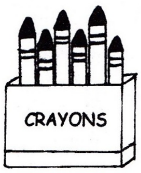

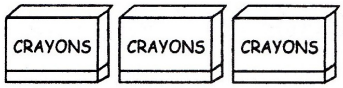

packets will have _____.

4. A balloon man has 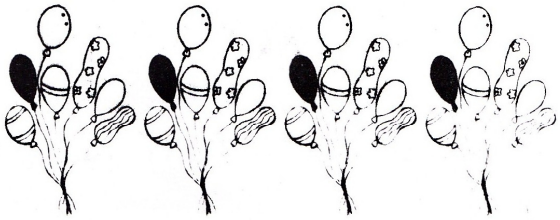

The total number of balloons he has is _____.

Downloaded from www.studiestoday.com