Downloaded from www.studiestoday.com

INTERNATIONAL INDIAN SCHOOL, RIYADH

2012 — **FINAL TERM WORKSHEET - 1** — 2013

CLASS II - MATHEMATICS

CHAPTER 7. DIVISION

I) Divide the following :

1.	12 ÷ 6 =	11.	18 ÷ 2 =
2.	16 ÷ 4 =	12.	40 ÷ 8 =
3.	36 ÷ 9 =	13.	35 ÷ 5 =
4.	21 ÷ 3 =	14.	30 ÷ 6 =
5.	20 ÷ 10 =	15.	72 ÷ 8 =
6.	42 ÷ 7 =	16.	24 ÷ 8 =
7.	48 ÷ 8 =	17.	40 ÷ 5 =
8.	32 ÷ 4 =	18.	36 ÷ 6 =
9.	72 ÷ 9 =	19.	54 ÷ 9 =
10.	56 ÷ 8 =	20.	64 ÷ 8 =

II)Encircle groups of 2. Complete the division sentences :-

1.

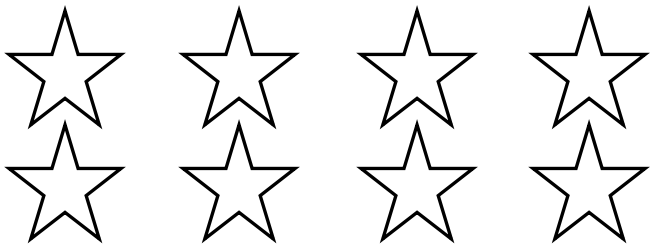

☐ ÷ 2 = ☐

2.

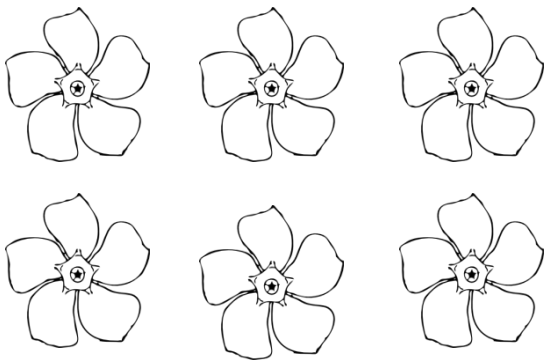

☐ ÷ 2 = ☐

Downloaded from www.studiestoday.com

Downloaded from www.studiestoday.com

III)Encircle groups of 5. Complete the division sentences :-

1.

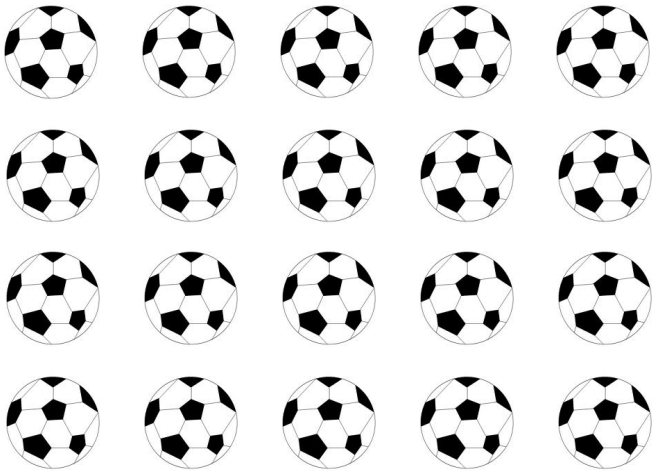

$\square \div 5 = \square$

2.

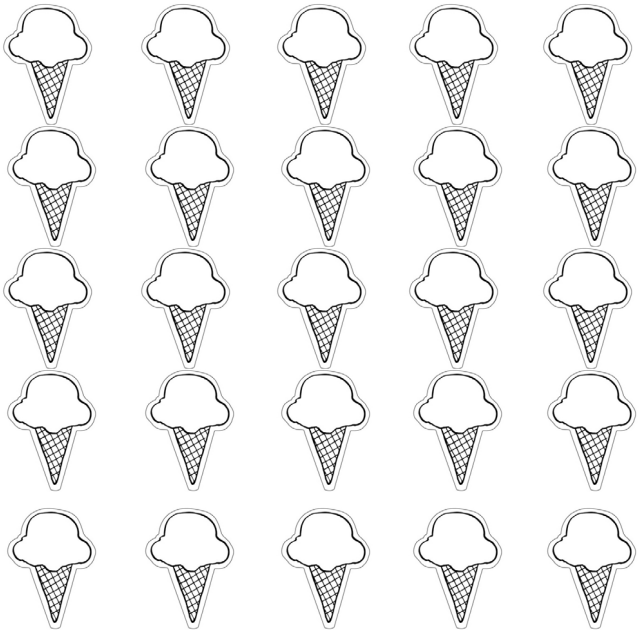

$\square \div 5 = \square$

3.

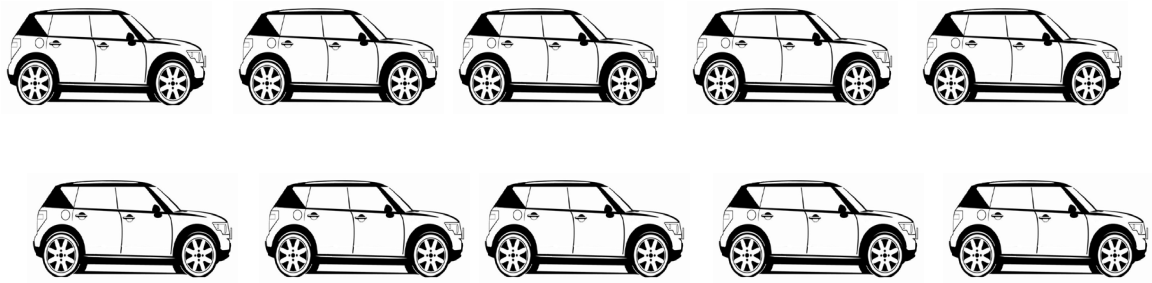

$\square \div 5 = \square$

Downloaded from www.studiestoday.com

Downloaded from www.studiestoday.com

IV)Encircle groups of 3. Complete the division sentences :-

1.

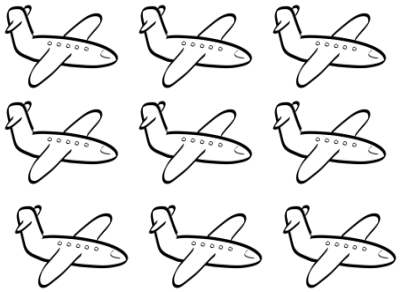

$\square \div 3 = \square$

2.

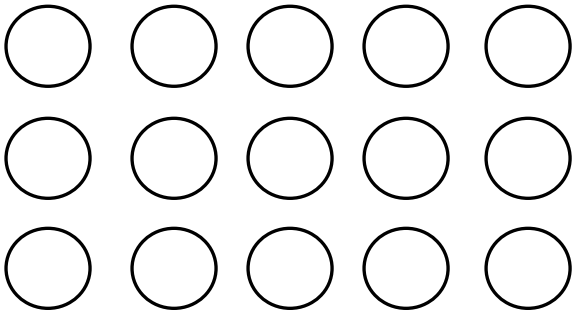

$\square \div 3 = \square$

3.

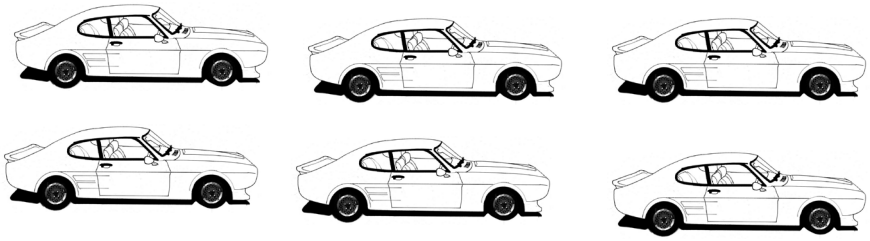

$\square \div 3 = \square$

4.

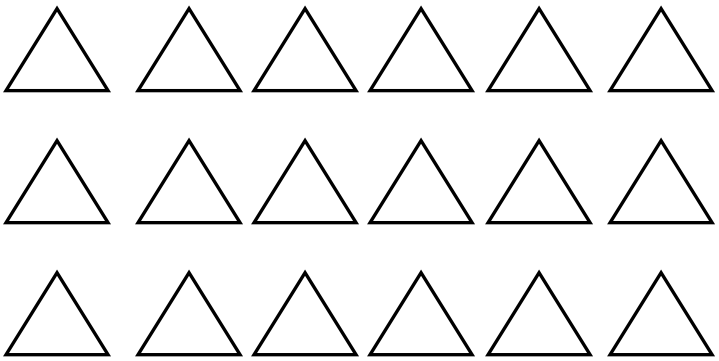

$\square \div 3 = \square$

Downloaded from www.studiestoday.com

Downloaded from www.studiestoday.com

V)Divide the following. Find the quotient and remainder :-

1. $2 \overline{)49}$

Quotient: ☐

Remainder: ☐

2. $3 \overline{)96}$

Quotient : ☐

Remainder: ☐

3. $5 \overline{)63}$

Quotient: ☐

Remainder: ☐

4. $6 \overline{)73}$

Quotient : : ☐

Remainder: ☐

5. $7 \overline{)79}$

Quotient: ☐ Remainder : ☐

6. $4 \overline{)59}$

Quotient: ☐ Remainder : ☐

Downloaded from www.studiestoday.com

Downloaded from www.studiestoday.com

7. $6 \overline{)68}$

Quotient: ☐

Remainder: ☐

8. $2 \overline{)79}$

Quotient : ☐

Remainder: ☐

9. $5 \overline{)83}$

Quotient: ☐

Remainder: ☐

10. $3 \overline{)95}$

Quotient : ☐

Remainder: ☐

11. $4 \overline{)64}$

12. $6 \overline{)84}$

Quotient: ☐ Remainder : ☐ Quotient: ☐ Remainder : ☐

Downloaded from www.studiestoday.com

Downloaded from www.studiestoday.com

13. $2\overline{)58}$

Quotient: ☐

Remainder: ☐

14. $3\overline{)69}$

Quotient : ☐

Remainder: ☐

15. $5\overline{)93}$

Quotient: ☐

Remainder: ☐

16. $6\overline{)93}$

Quotient : ☐

Remainder: ☐

17. $4\overline{)84}$

Quotient: ☐ Remainder : ☐

18. $5\overline{)65}$

Quotient: ☐ Remainder : ☐

Downloaded from www.studiestoday.com