Downloaded from www.studiestoday.com

WORK SHEET NO. 2 Date_____

Month_____

Competency: - Understanding basic concepts: -

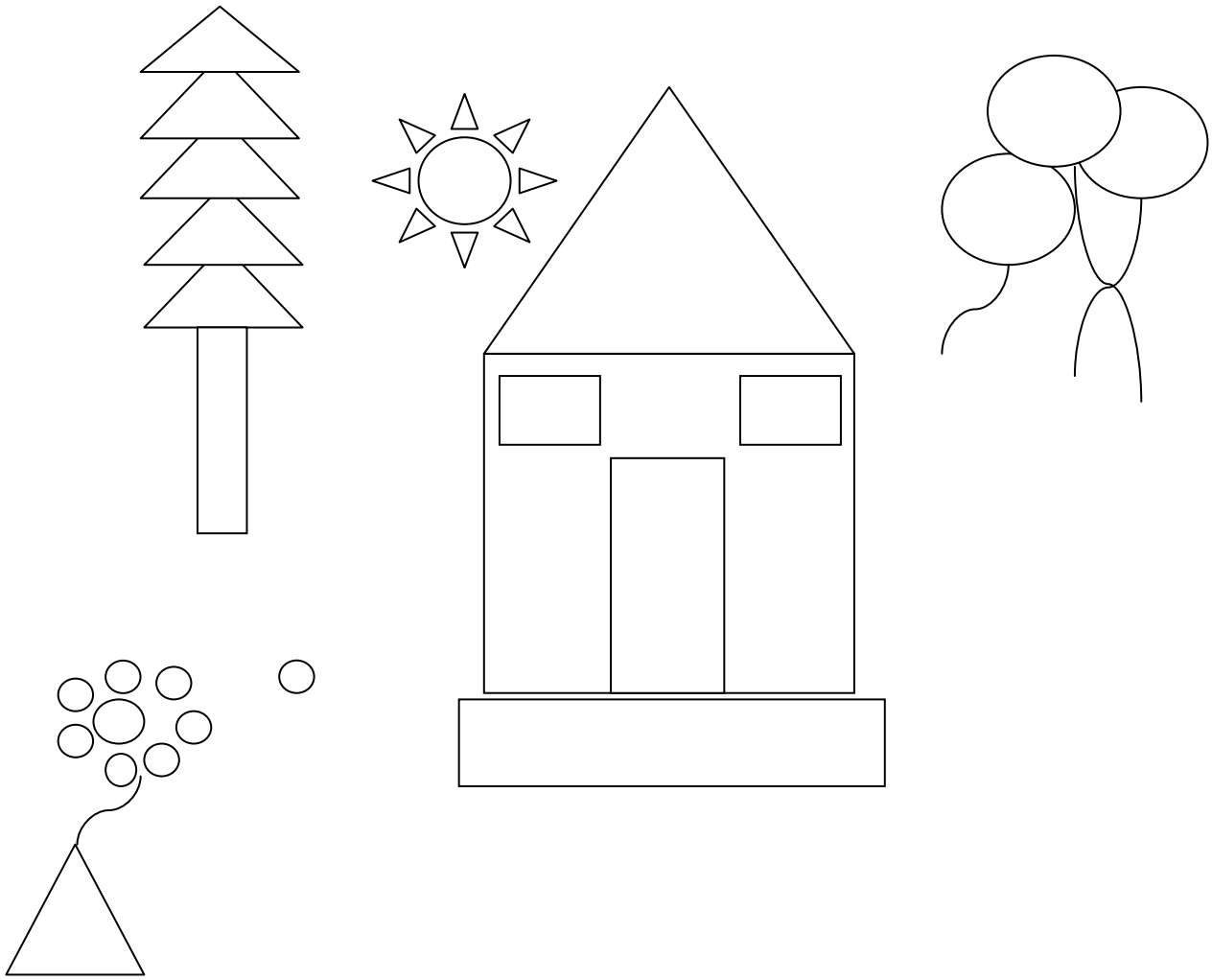

1.

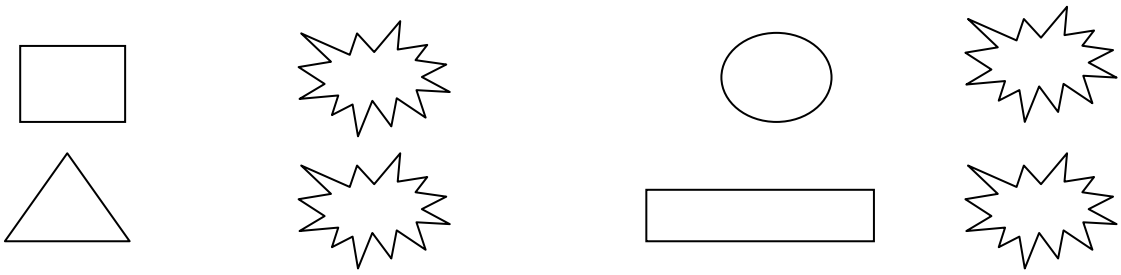

Count the following shapes in the above picture .

Teacher's sign **Parent's sign**

Downloaded from www.studiestoday.com