Downloaded from www.studiestoday.com

Assignment – 7

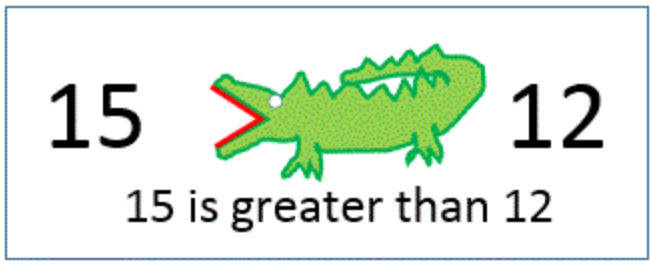

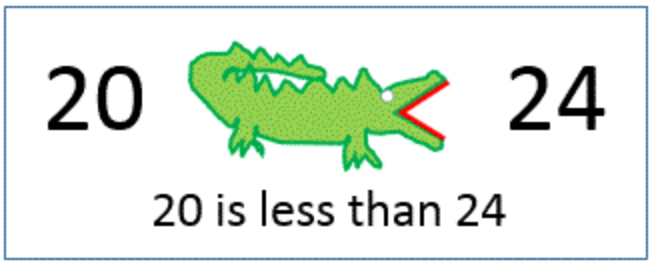

Q. Count and Compare (> < =).

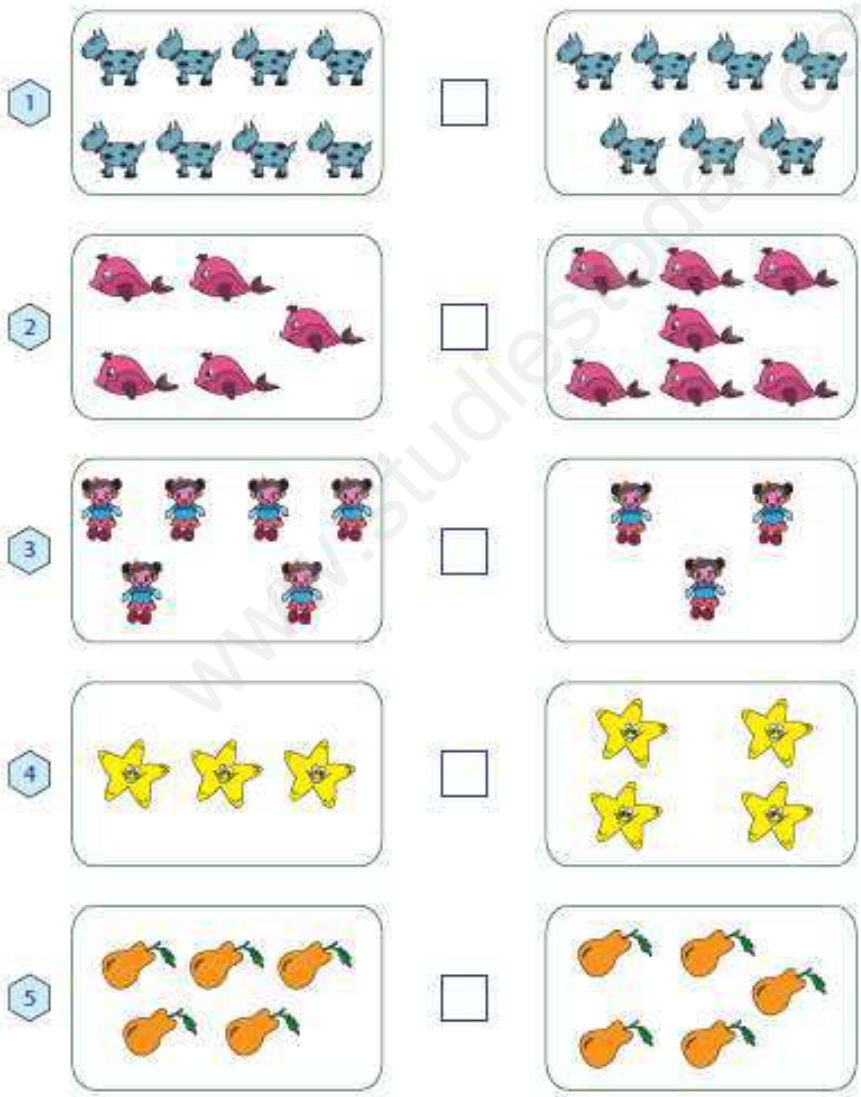

Downloaded from www.studiestoday.com