Downloaded from www.studiestoday.com

SEEDLING SCHOOL

FA-IV worksheet 2013-14

class - I **subject - eVs**

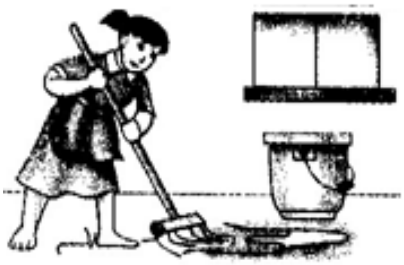

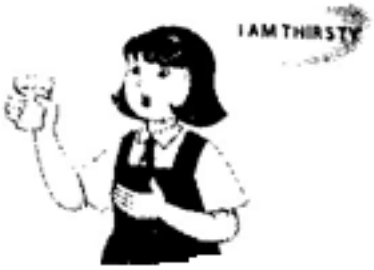

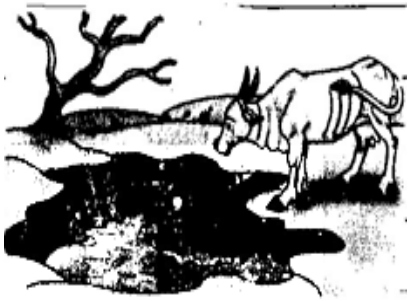

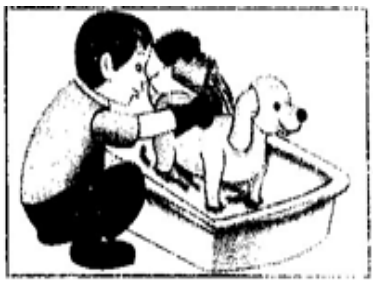

Look at the picture and write uses of water.

_____

_____

_____

_____

_____

_____

_____

_____

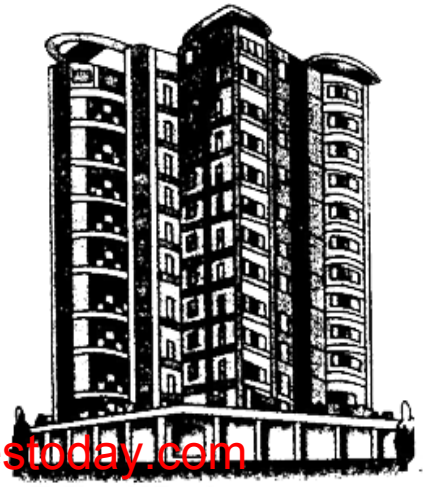

Name the picture.

_____

Downloaded from www.studiestoday.com

Jumbled Words Downloaded from www.studiestoday.com

1.

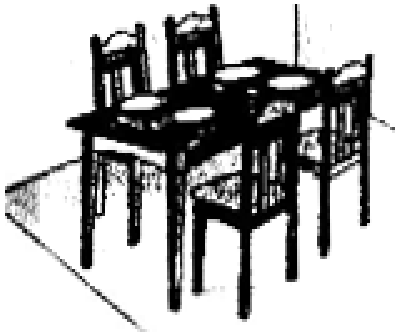

I N N G I D O O M R

_____

2.

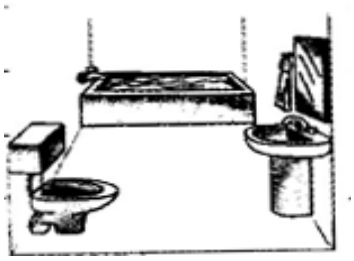

A T H B O O R M

_____

3.

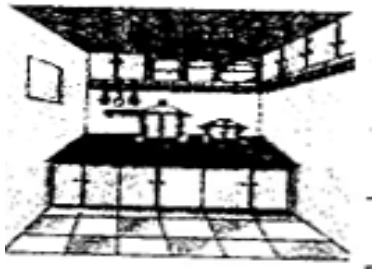

I T C H E N K

_____

4.

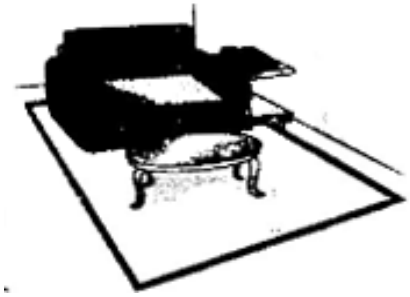

R D A W I N G O O M R

_____

5.

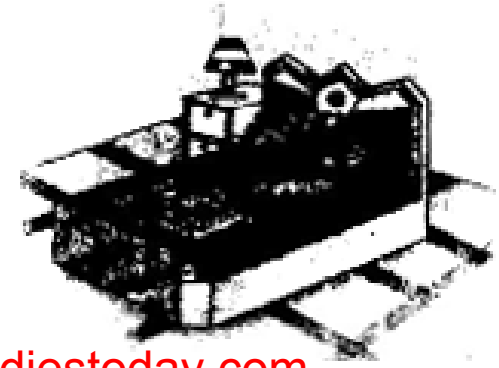

E D B O O R M

_____

Downloaded from www.studiestoday.com

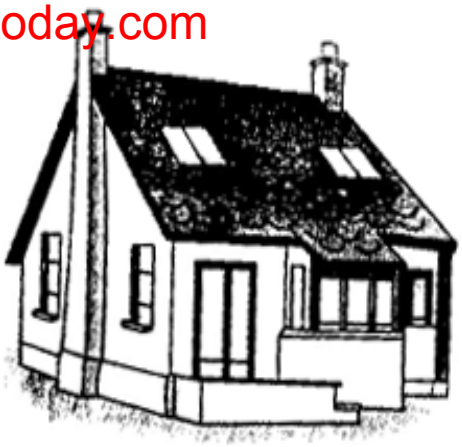

This is a house.

Downloaded from www.studiestoday.com

It is made up of _____

_____, _____ and

_____. It is mostly

found in _____.

Look at the picture and write who need water to live

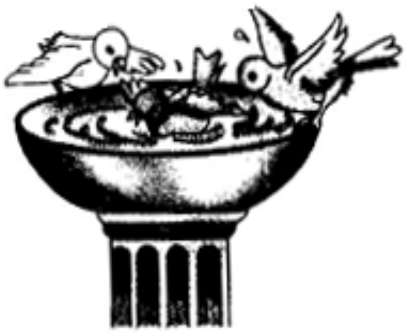	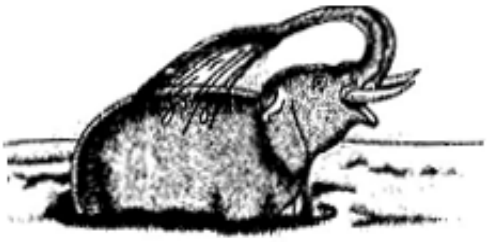	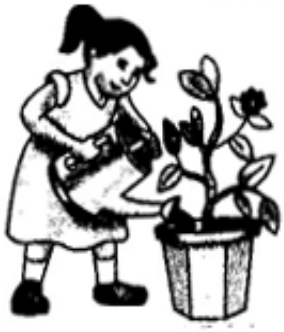

_____ _____ _____

Write the name of the room where these things are used.

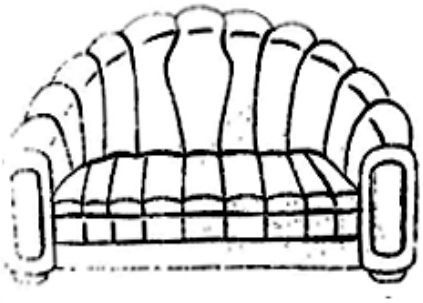

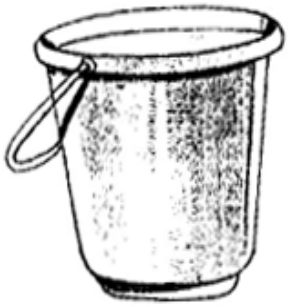

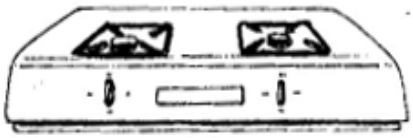

_____ _____ _____

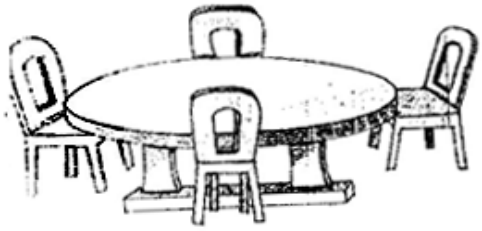

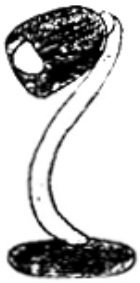

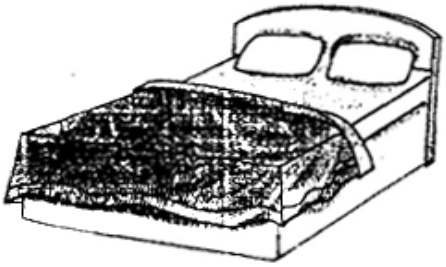

Downloaded from www.studiestoday.com

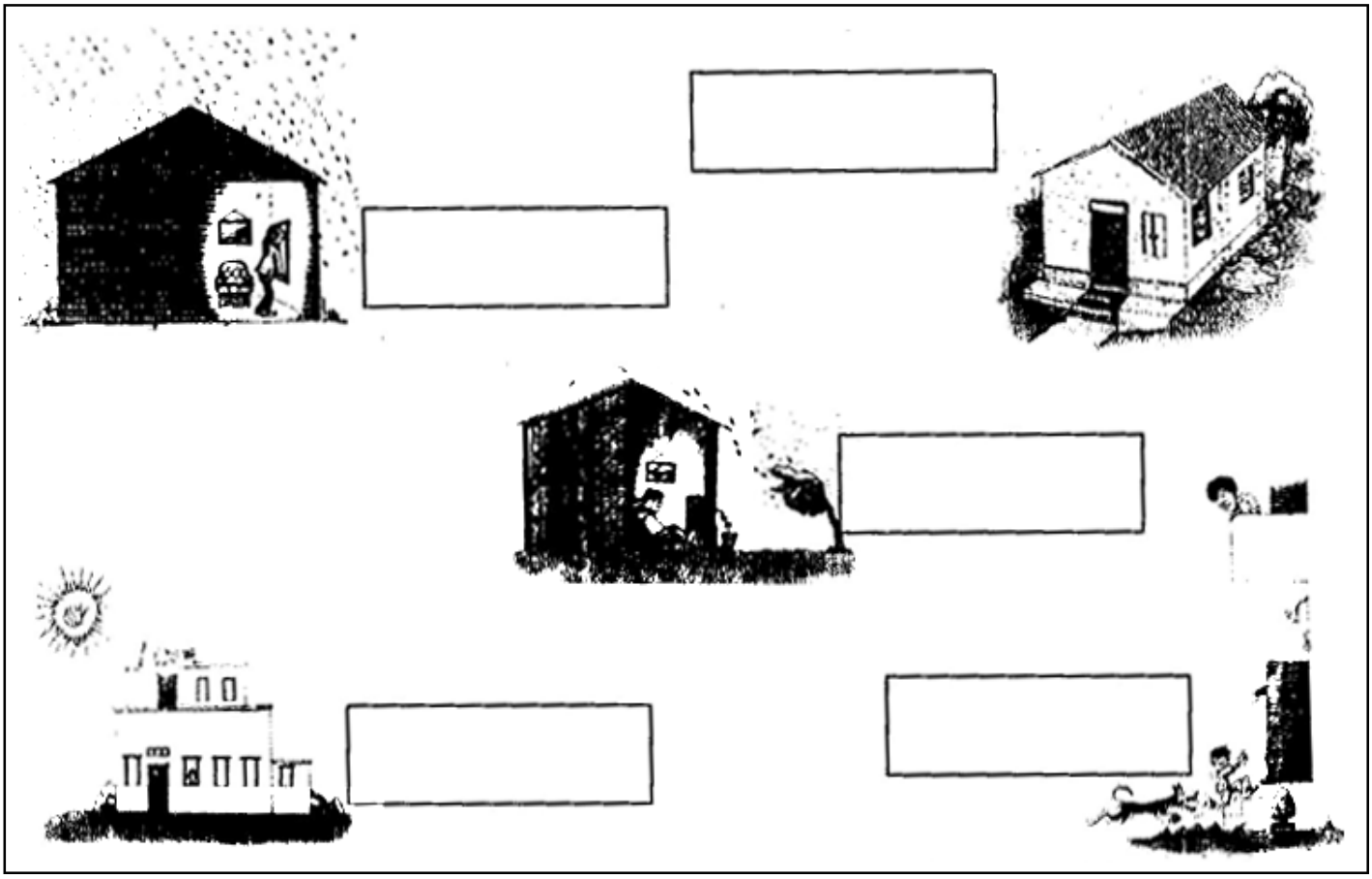

What does a house protect us from. Name them

Downloaded from www.studiestoday.com

Name 2 each

1. Two kinds of houses.

_____ _____

2. Pucca house.

_____ _____

3. neighbourhood places

_____ _____

4. 2 things we use in bathroom.

_____ _____

Downloaded from www.studiestoday.com

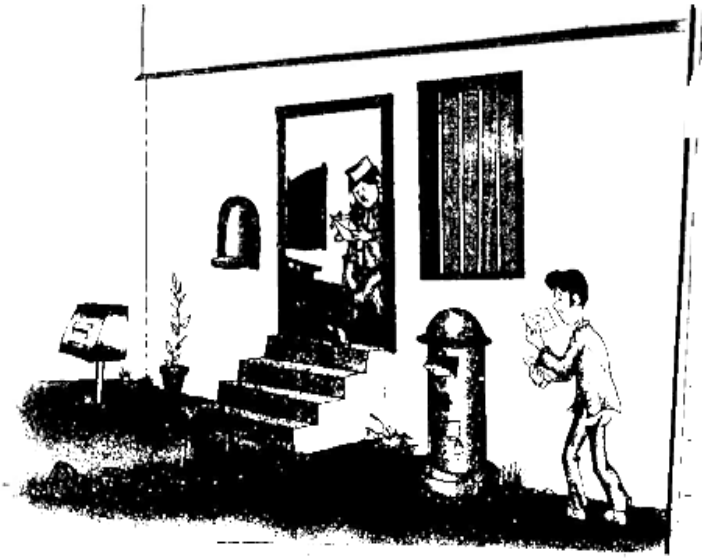

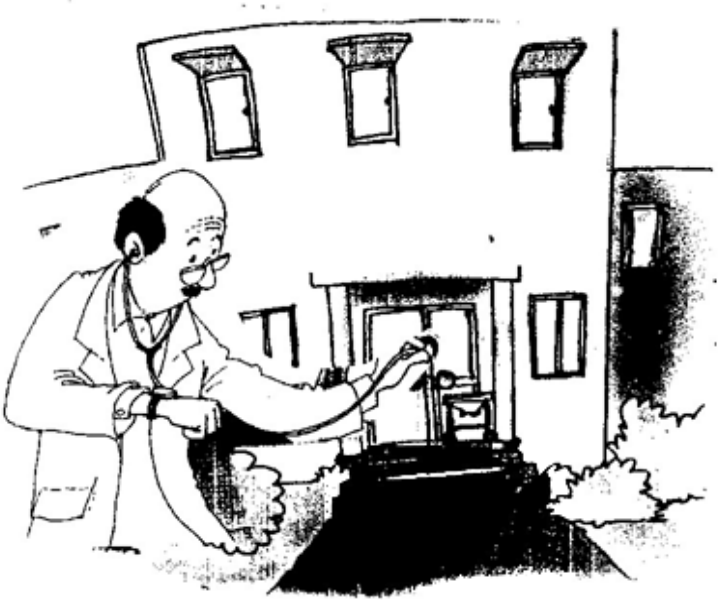

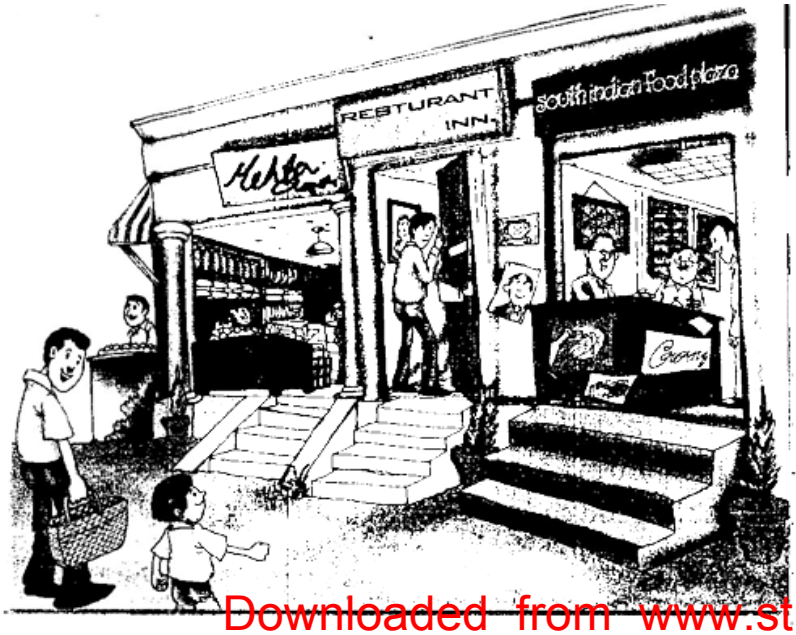

Name these neighbourhood places.

Downloaded from www.studiestoday.com

Downloaded from www.studiestoday.com

Fill in the blanks :

Downloaded from www.studiestoday.com

1. Plants cannot live without _____.

2. We should never _____ water.

3. We use water in many _____.

4. _____ need water to live.

5. We _____ our guest in _____.

6. We keep our _____ in the store room.

7. We keep our house _____ and _____.

8. There are different rooms for _____.

9. We get _____, _____ and send _____ from post office.

10. _____ let in fresh air and _____.

Question and Answer

Q.1 What is a pucca house ?

_____

_____

_____

Q.2 What is a house ?

_____

Downloaded from www.studiestoday.com

Q.3 What is neighbourhood ?

Downloaded from www.studiestoday.com

_____

_____

_____

Q.4 What is a Kutcha house ?

_____

_____

_____

Name 2 each

1. Uses of Water

_____ _____

2. need water to live

_____ _____

Answer in one word .

1. Where do we keep our money safe ?

_____

_____

2. From where do we buy our daily need things.

_____

Downloaded from www.studiestoday.com

3. From where do we catch a bus ?

Downloaded from www.studiestoday.com

_____

4. From where do we buy stamps and postcards ?

_____

_____

_____

_____

Draw colour and label a Kutcha house.

Downloaded from www.studiestoday.com